basic education

Department:
Basic Education
REPUBLIC OF SOUTH AFRICA

SENIOR CERTIFICATE EXAMINATIONS/ NATIONAL SENIOR CERTIFICATE EXAMINATIONS

ELECTRICAL TECHNOLOGY: ELECTRONICS

2022

MARKS: 200

TIME: 3 hours

This question paper consists of 25 pages, a 1-page formula sheet and 4 answer sheets.

Copyright reserved

INSTRUCTIONS AND INFORMATION

1. This question paper consists of SIX questions.

2. Answer ALL the questions.

3. Answer the following questions on the attached ANSWER SHEETS:

   QUESTIONS 4.2.1, 4.2.2, 4.3.3 and 4.7.3
   QUESTIONS 5.3.5, 5.4.6, 5.6.1 and 5.6.2
   QUESTION 6.5.3

4. Write your centre number and examination number on every ANSWER SHEET and hand them in with your ANSWER BOOK, whether you have used them or not.

5. Sketches and diagrams must be large, neat and FULLY LABELLED.

6. Show ALL calculations and round off answers correctly to TWO decimal places.

7. Number the answers correctly according to the numbering system used in this question paper.

8. You may use a non-programmable calculator.

9. Calculations must include:

   9.1 Formulae and manipulations where needed

   9.2 Correct replacement of values

   9.3 Correct answers and relevant units where applicable

10. A formula sheet is attached at the end of this question paper.

11. Write neatly and legibly.

QUESTION 1: MULTIPLE-CHOICE QUESTIONS

Various options are provided as possible answers to the following questions. Choose the answer and write only the letter (A–D) next to the question numbers (1.1.1 to 1.1.15) in the ANSWER BOOK, e.g. 1.16 D.

1.1 The layer(s) of the skin that is/are affected by a third-degree burn would be …

A the outer layer.
B the second layer.
C all layers of the skin.
D None of the above-mentioned (1)

1.2 The power factor in an RLC series circuit will be lagging if V_L …

A is greater than V_C.
B is less than V_C.
C is equal to V_C.
D None of the above-mentioned (1)

1.3 A circuit has a resistance of R ohm, inductance of L henry and a capacitance of C farad connected in series. The power factor of the circuit will be at unity (1) when …

A X_L is less than X_C.
B X_L is greater than X_C.
C $X_L = X_C$.
D R = 0. (1)

1.4 Which ONE of the following conditions exists in a resonant parallel RLC circuit?

A The impedance is minimum.
B The impedance is maximum.
C The total current is maximum.
D The power factor is lagging. (1)

1.5 The … is a device that relies on the creation of an electric field within the channel to control current flow.

A Darlington pair transistor
B unijunction transistor
C field-effect transistor
D operational amplifier (1)

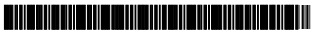

1.6 When applying a signal to the inverting input of an op amp, phase shift is achieved by the …

A cut-off frequency.
B internal amplifier circuits.
C notch frequency.
D unity-gain frequency. (1)

1.7 Negative feedback in an op amp …

A increases the input and output impedances.
B decreases the output impedance and the bandwidth.
C increases the input impedance and the bandwidth.
D does not affect impedances or the bandwidth. (1)

1.8 Open-loop gain with reference to op amps is when …

A a feedback resistor is connected from the output to the inverting input.
B no feedback resistor is connected from the output to the input.
C a capacitor is connected from the output to the inverting input.
D a feedback resistor is connected from the output to the non-inverting input. (1)

1.9 When a triangular waveform is applied to the input of a differentiator, the output waveform will be a/an …

A DC level.
B inverted triangular waveform.
C first harmonic frequency of the triangular waveform.
D square waveform. (1)

1.10 The basic circuit of a passive RC differentiator is a …

A capacitor in series with the input and a resistor in parallel with the output.
B resistor in series with the input and a capacitor in parallel with the output.
C resistor in series with the input and a resistor in parallel with the output.
D capacitor in series with the input and a capacitor in parallel with the output. (1)

1.11 A/An … circuit is used to clean up an input signal which has been distorted.

A integrator
B differentiator
C Schmitt trigger
D comparator (1)

1.12 In a class C amplifier, the output collector current will flow through the transistor for … of the input cycle.

A more than 180º
B 90º
C 360º
D less than 180º (1)

1.13 The operation of a relaxation oscillator is based on …

A the charging and discharging of a capacitor.
B a highly selective resonant circuit.
C a very stable supply voltage.
D lower power consumption. (1)

1.14 For an oscillator to maintain oscillation, the gain must be …

A 1.
B less than 1.
C greater than 1.
D equal to β. (1)

1.15 A bipolar junction transistor class B push-pull amplifier with no transformer coupling uses …

A two NPN transistors.
B two PNP transistors.
C one NPN transistor.
D complementary symmetrical transistors. (1)

[15]

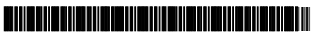

QUESTION 2: OCCUPATIONAL HEALTH AND SAFETY

2.1 Explain the term *machinery* with reference to the Occupational Health and Safety Act, 1993 (Act 85 of 1993). (2)

2.2 Explain the term *critical incident* with regard to emergencies. (2)

2.3 State TWO steps you should take when you discover a fire in an electrical workshop. (2)

2.4 State the importance of wearing a face mask in the workshop. (2)

2.5 Name TWO environmental considerations when working with chemicals during the printed circuit board manufacturing process. (2)

[10]

QUESTION 3: RLC CIRCUITS

3.1 Define a *phasor diagram* with reference to RLC circuits connected across an alternating voltage supply. (2)

3.

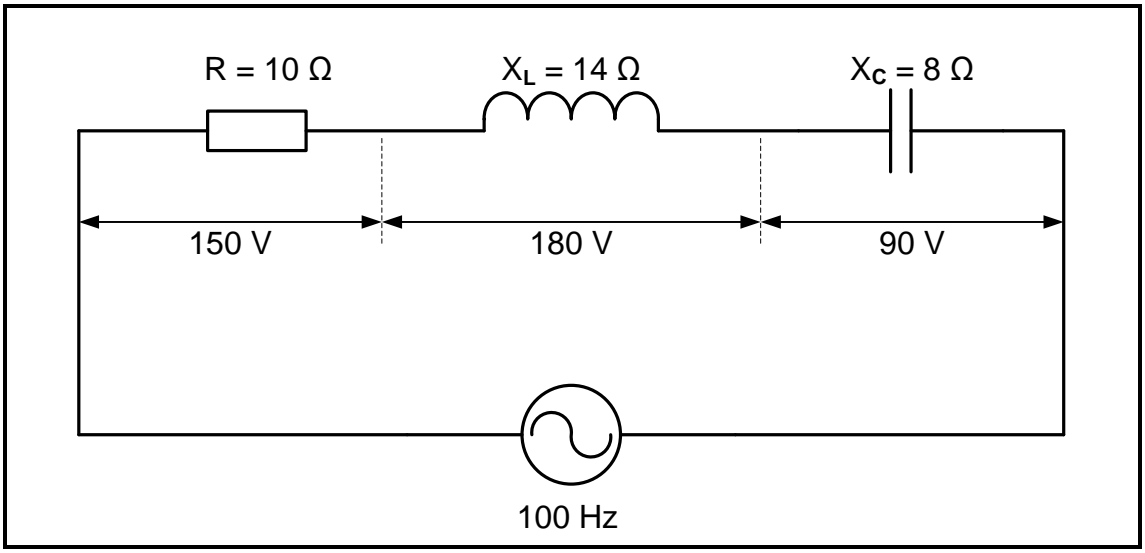

FIGURE 3.2: SERIES RLC CIRCUIT

2 FIGURE 3.2 below shows an RLC series circuit which consists of a resistor with a resistance of 10 Ω, an inductor with an inductive reactance of 14 Ω and a capacitor with a capacitive reactance of 8 Ω, all connected across an alternating supply of 100 Hz.

Given:

$R = 10\ \Omega$
$X_C = 8\ \Omega$
$X_L = 14\ \Omega$
$V_R = 150$ V
$V_L = 180$ V
$V_C = 90$ V
$f = 100$ Hz

3.2.1 Calculate the total supply voltage applied to the circuit. (3)

3.2.2 Discuss whether the power factor will be leading or lagging. (3)

3.

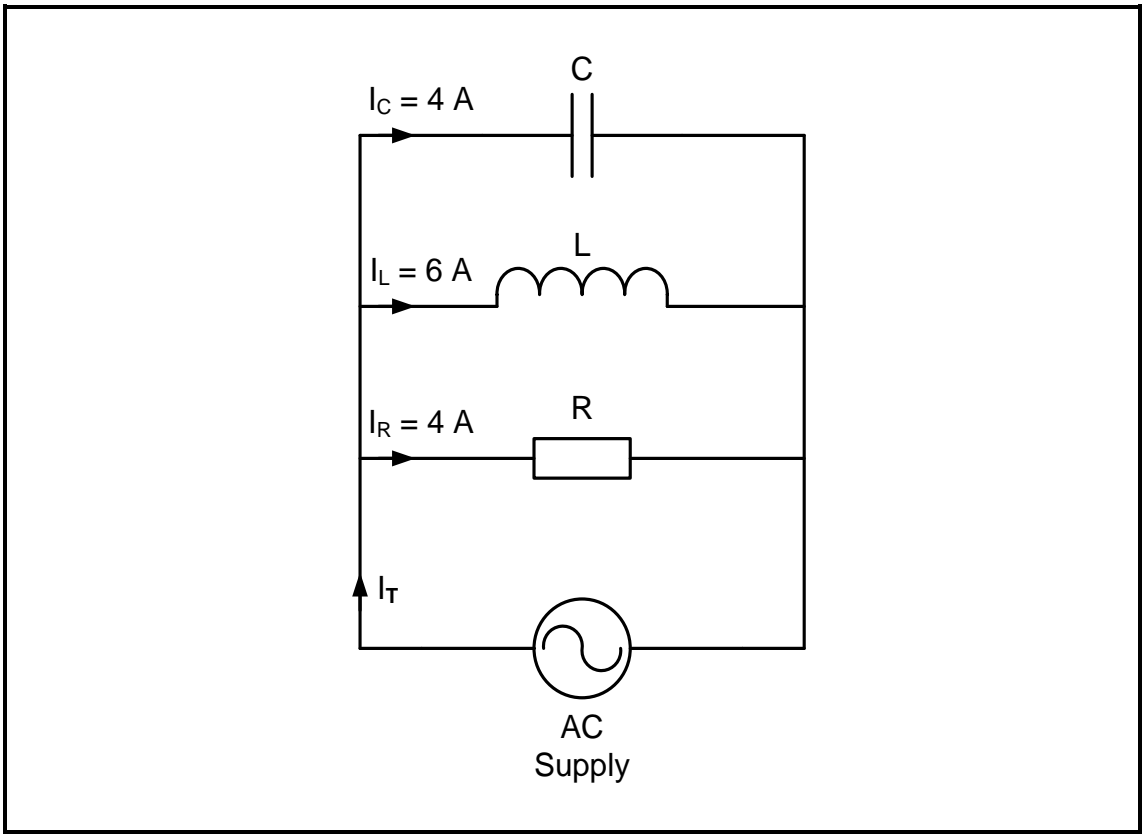

FIGURE 3.3: PARALLEL RLC CIRCUIT

3 Refer to FIGURE 3.3 below and answer the questions that follow.

Given:

Ic = 4 A
I_L = 6 A
I_R = 4 A

3.3.1 Calculate the total current. (3)

3.3.2 Calculate the phase angle. (3)

3.3.3 Draw the phasor diagram for FIGURE 3.3. (4)

3.3.4 Motivate with a reason if the circuit is predominately capacitive or inductive. (2)

3.

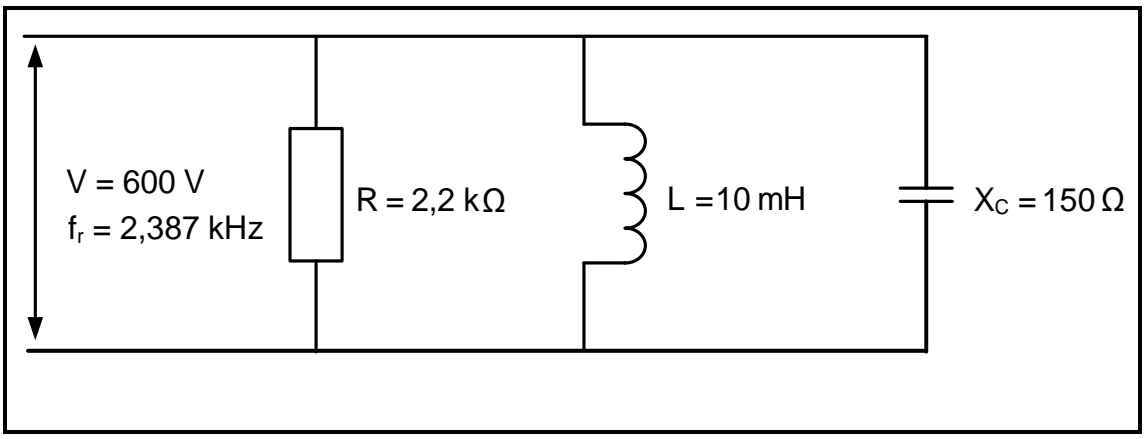

FIGURE 3.4: RESONANT RLC CIRCUIT

4 Refer to FIGURE 3.4 below and answer the questions that follow.

3.4.1 Calculate the quality factor of the circuit. (3)

3.4.2 Calculate the bandwidth. (3)

3.4.3 Calculate the value of the capacitor. (3)

3.4.4 Define the term *selectivity* with reference to resonant circuits. (2)

3.

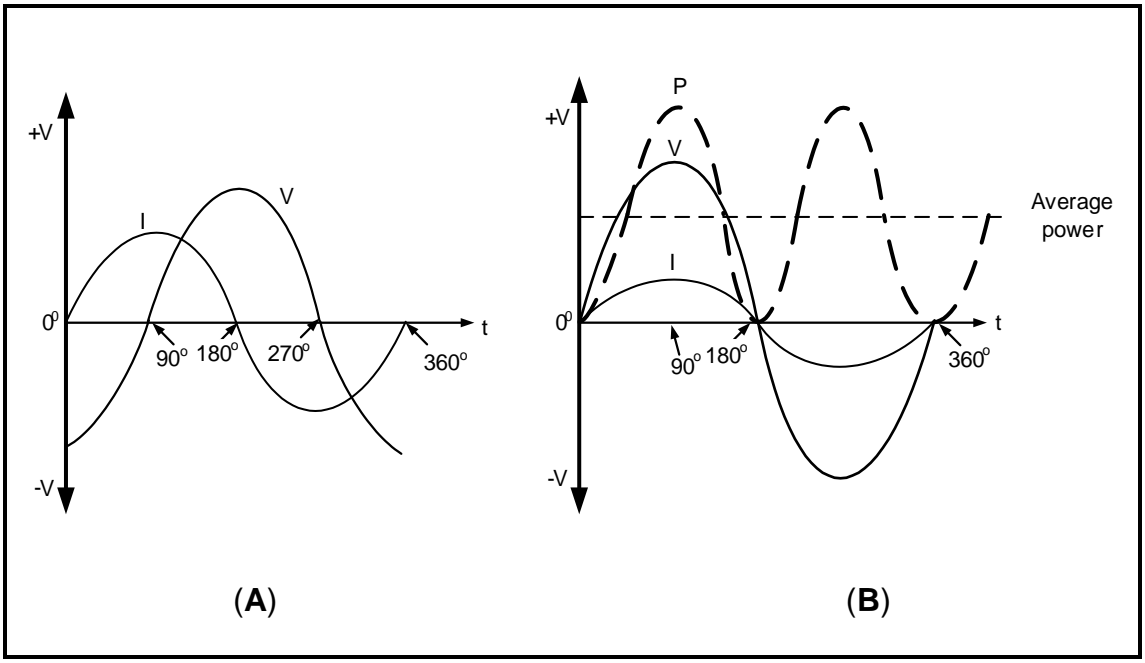

FIGURE 3.5: CURRENT, VOLTAGE AND POWER WAVEFORMS

5 Refer to FIGURE 3.5 below and answer the questions that follow.

3.5.1 State with a reason the type of component that produces the waveform in FIGURE 3.5 **(A)**. (2)

3.5.2 Identify the component across which power is dissipated in FIGURE 3.5 **(B)**. Motivate your answer. (2)

[35]

QUESTION 4: SEMICONDUCTORS

4.1 Draw a fully labelled IEC symbol of a unijunction transistor. (3)

4.

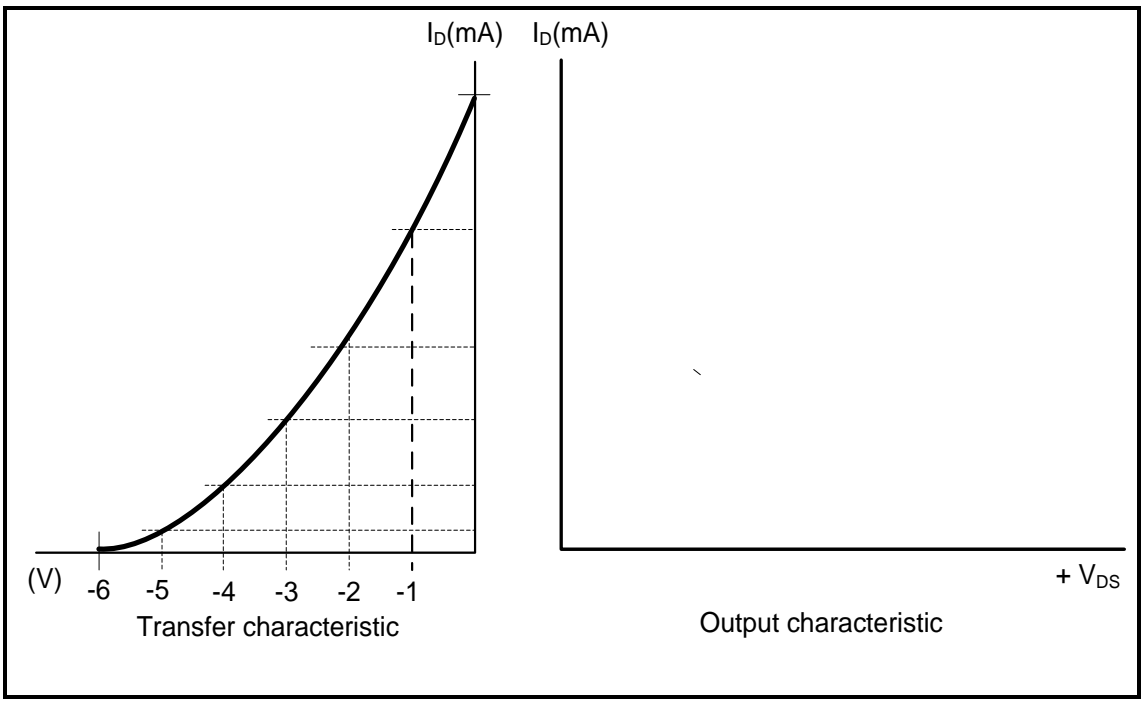

FIGURE 4.2: TRANSFER CHARACTERISTIC OF JFET

2 Refer to FIGURE 4.2 below and answer the questions that follow.

4.2.1 Draw a fully labelled output characteristic curve of the n-channel junction field-effect transistor (JFET) for the given transfer characteristic shown in FIGURE 4.2 on the ANSWER SHEET for QUESTION 4.2.1. (3)

4.2.

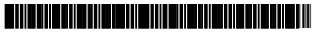

2 On the ANSWER SHEET for QUESTION 4.2.2, indicate the pinch-off voltage on the output characteristic curve if V_{GS} = -1 V. (1)

4.

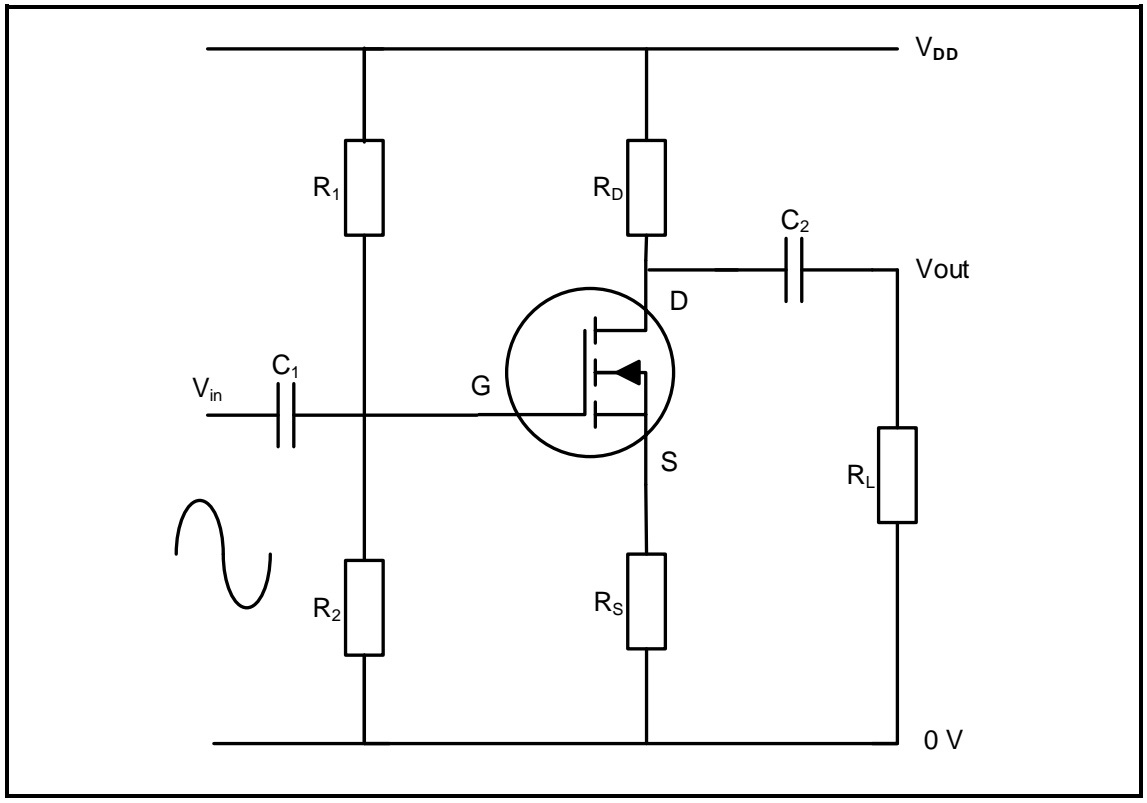

FIGURE 4.3: AMPLIFIER CIRCUIT DIAGRAM

3 Refer to FIGURE 4.3 below and answer the questions that follow.

4.3.1 Identify the amplifier circuit diagram in FIGURE 4.3. (2)

4.3.2 Describe how the circuit will be able to amplify the input signal as a linear amplifier. (3)

4.3.

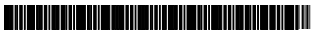

3 Complete the input transfer characteristic curve of the circuit diagram in FIGURE 4.3 by using the information provided on the ANSWER SHEET for QUESTION 4.3.3. (3)

4.

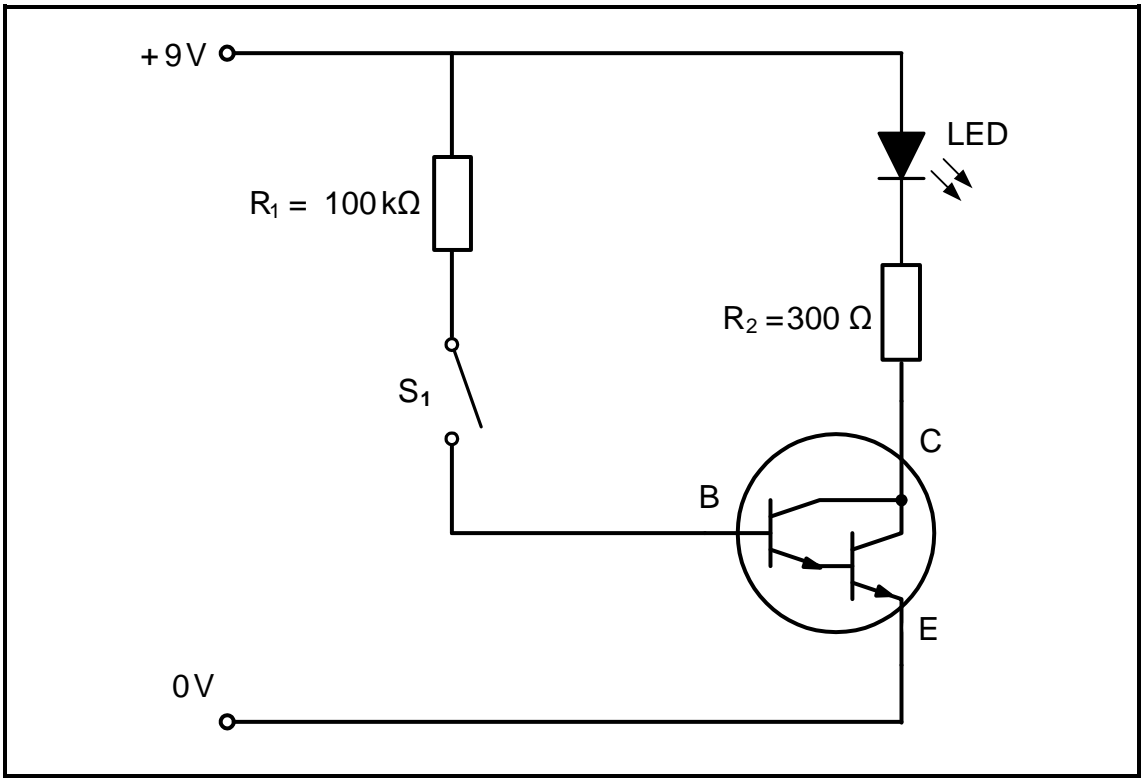

FIGURE 4.4: TRANSISTOR CIRCUIT DIAGRAM

4 Refer to FIGURE 4.4 below and answer the questions that follow.

4.4.1 Identify the application of the transistor circuit diagram in FIGURE 4.4. (1)

4.4.2 Briefly describe the operation of the circuit when the switch is closed. (3)

4.

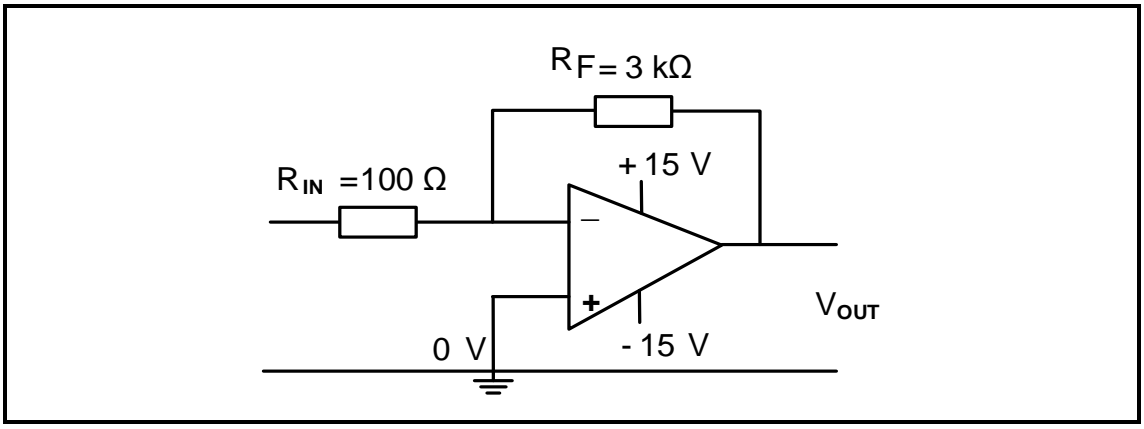

FIGURE 4.5: INVERTING OP AMP

5 Refer to FIGURE 4.5 below and answer the questions that follow.

4.5.1 State why the circuit is called an inverting op amp. (1)

4.5.2 Explain how the gain of the op amp is controlled. (2)

4.5.3 Calculate the gain of the op amp. (3)

4.

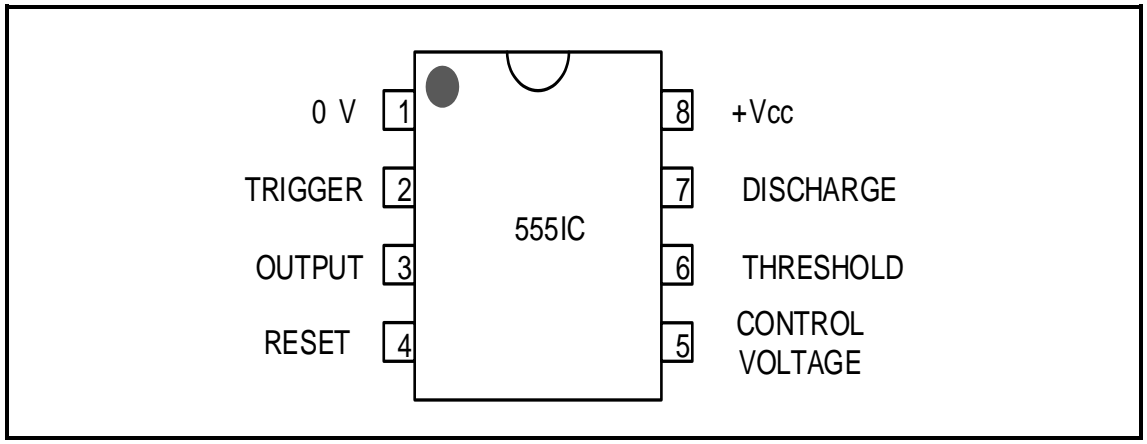

FIGURE 4.6: 555 IC PIN LAYOUT

6 FIGURE 4.6 below shows the 555 IC. Answer the questions that follow.

4.6.1 Briefly describe the functions of pin 6 with reference to the 555 IC. (3)

4.6.2 State the supply voltage range at which the 555 IC operates. (2)

4.6.3 Explain the function of the SR flip-flop in the internal circuit of the 555 timer. (2)

4.

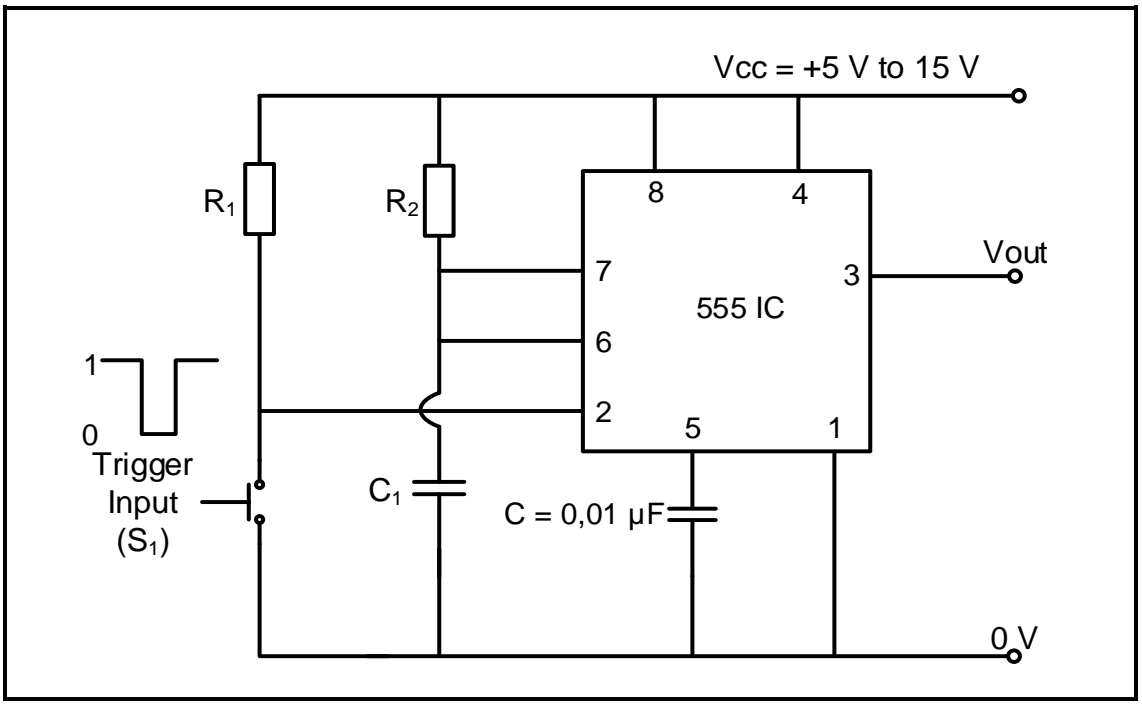

FIGURE 4.7: 555 IC MULTIVIBRATOR

7 Refer to FIGURE 4.7 below and answer the questions that follow.

4.7.1 Identify the multivibrator in FIGURE 4.7. (1)

4.7.2 Give a brief description of what happens when the push-to-make switch (S_1) is activated. (4)

4.7.3 Draw on the ANSWER SHEET for QUESTION 4.7.3 the voltage waveform of the capacitor $\mathbf{C_1}$ and the output voltage waveform when the trigger input is pressed. (4)

4.

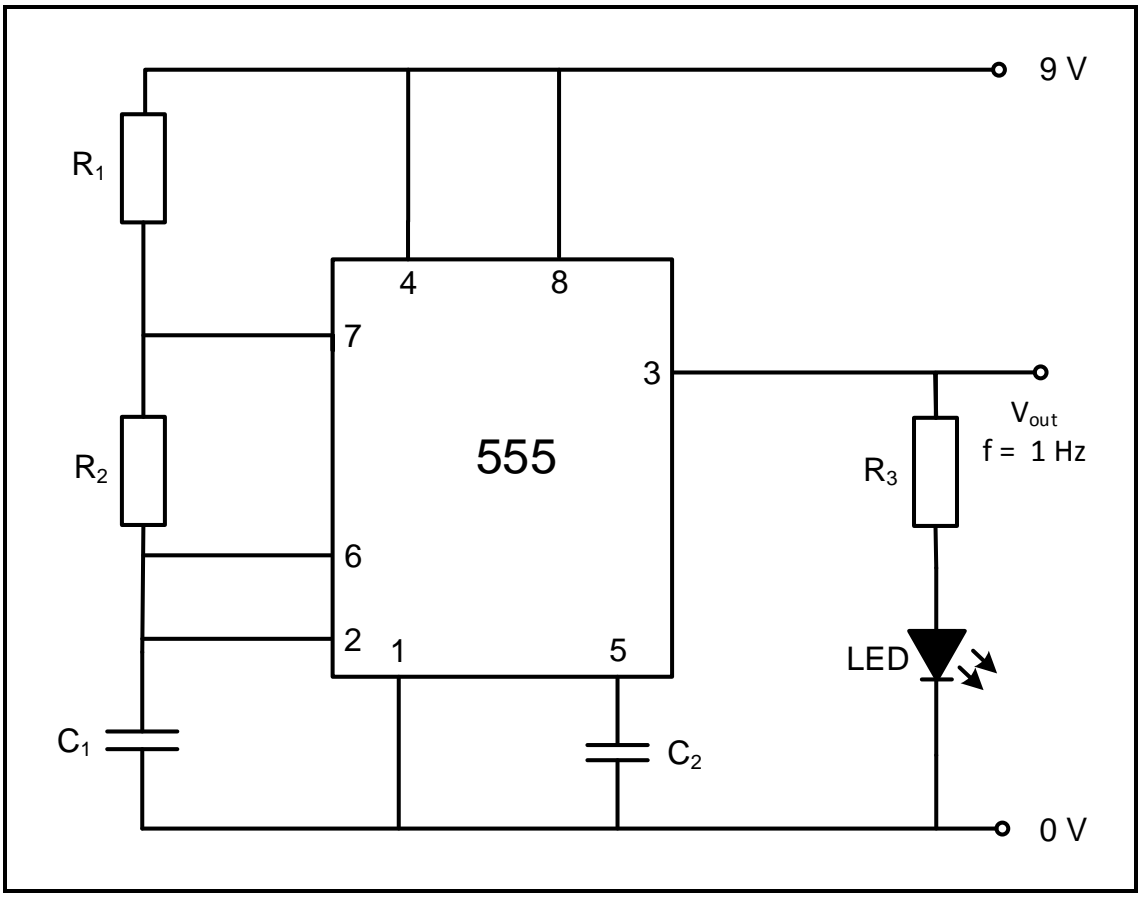

FIGURE 4.8: ASTABLE MULTIVIBRATOR

8 Refer to FIGURE 4.8 below which has an output frequency of 1 hertz and answer the questions that follow.

4.8.1 Explain the mode (state) of the LED. (2)

4.8.2 Explain the effect on the LED when:

(a) **R_2** is halved (1)

(b) The value of **C_1** is doubled (1)

[45]

QUESTION 5: SWITCHING CIRCUITS

5.1 Name the type of multivibrator that:

5.1.1 Produces one pulse cycle of 'high' and 'low' when a trigger pulse is applied to its input (1)

5.1.2 Changes state when a trigger pulse is applied and remains in that state (1)

5.

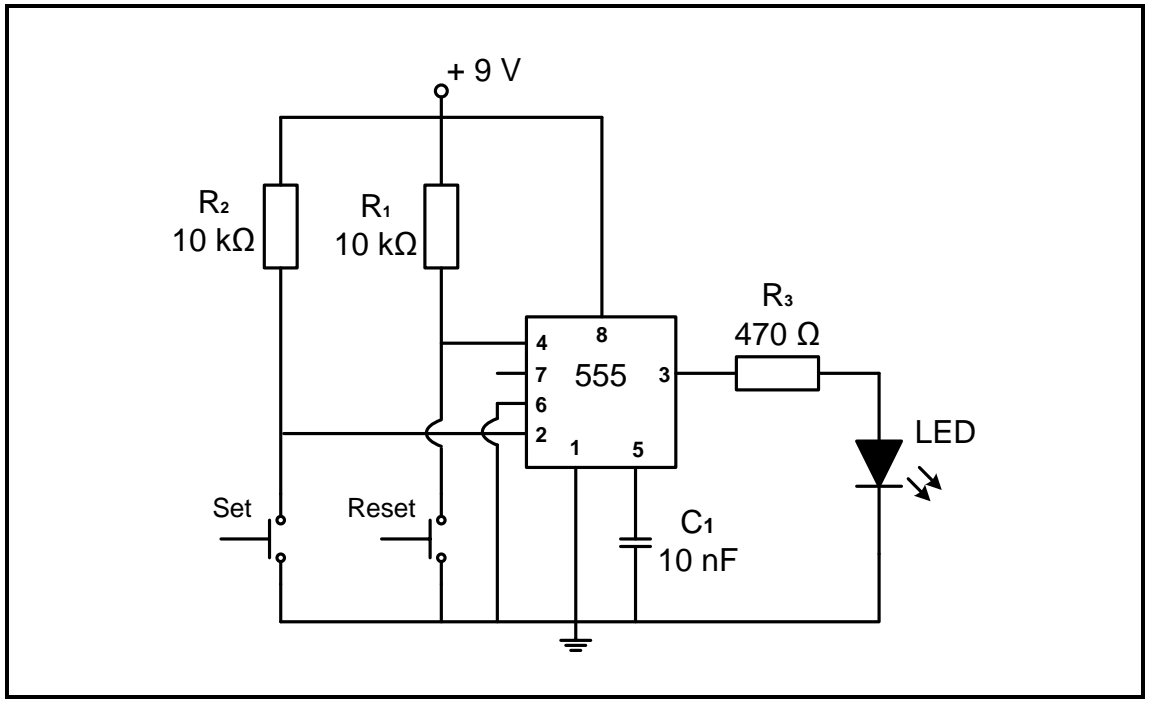

FIGURE 5.2: BI-STABLE MULTIVIBRATOR

2 Refer to FIGURE 5.2 below and answer the questions that follow.

5.2.1 Name the function of resistors:

(a) **R_1** (1)

(b) **R_3** (1)

5.2.2 Identify the state of the LED when trigger pin 2 is high. (1)

5.2.3 Explain what happens in the circuit when the set switch is pressed. (2)

5.2.4 Explain the purpose of connecting pin 6 to ground. (2)

5.

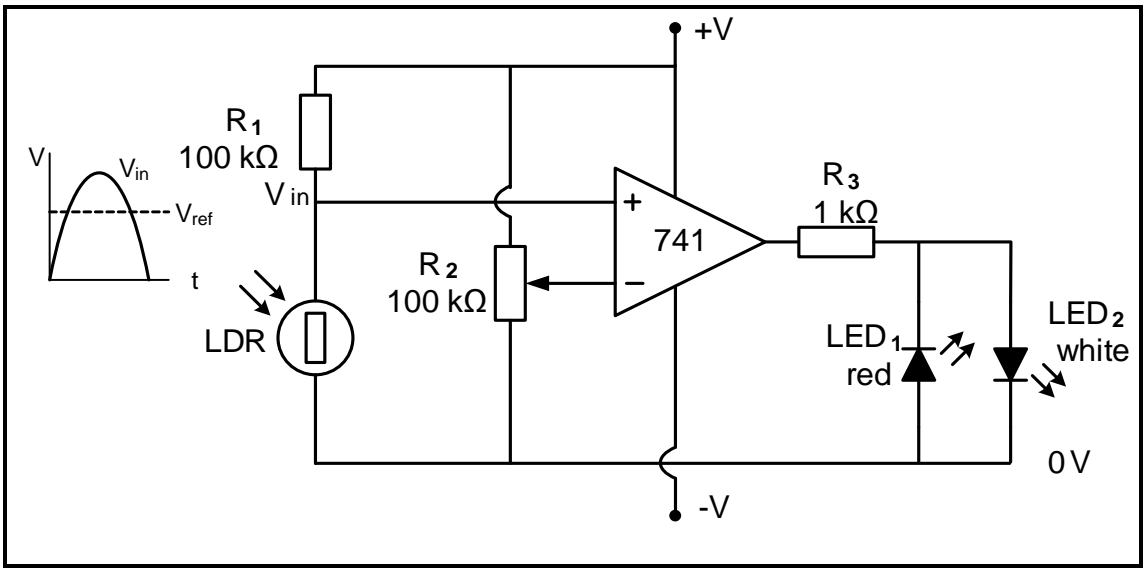

FIGURE 5.3: OP AMP COMPARATOR AS A DARK SENSOR

3 FIGURE 5.3 below shows an op amp as a comparator. The resistance of the LDR increases as the level of light falls.

5.3.1 State the purpose of **R_2.** (1)

5.3.2 Explain how an increase in the level of light affects the voltage on the non-inverting input. (2)

5.3.3 Explain the operation of the circuit with reference to the voltages on the input terminals and the output voltage. (3)

5.3.4 Predict the state of **LED_1** and **LED_2** when the voltage on the inverting terminal is higher than the voltage on the non-inverting terminal. (2)

5.3.5 Draw the output on the ANSWER SHEET for QUESTION 5.3.5. (3)

5.

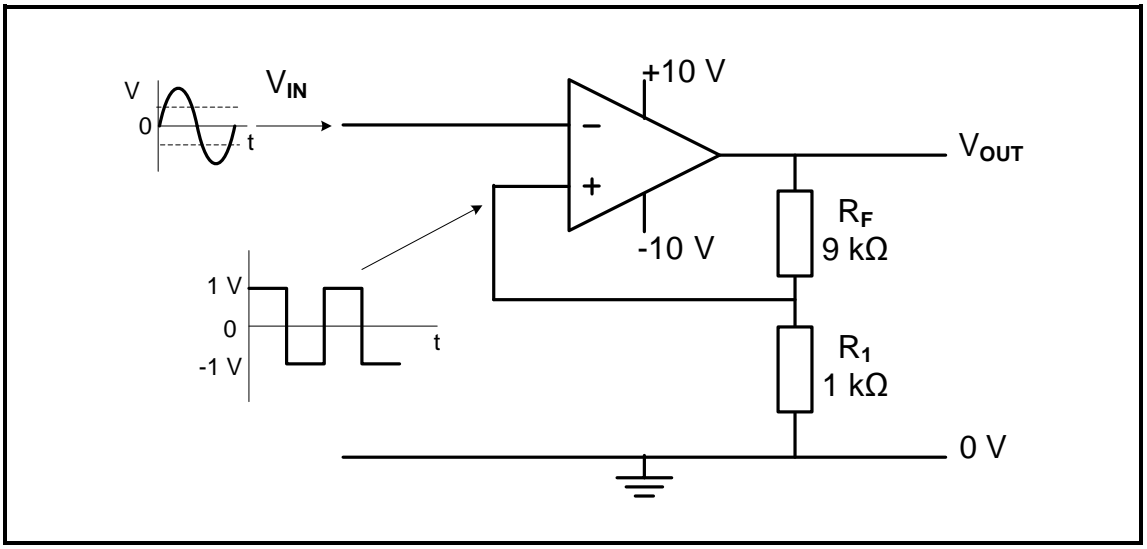

FIGURE 5.4: SCHMITT TRIGGER

4 Refer to FIGURE 5.4 below and answer the questions that follow.

5.4.1 Identify the type of Schmitt trigger circuit. (1)

5.4.2 Determine the value of the output voltage when the voltage on the non-inverting input is -1 V. (1)

5.4.3 State whether this circuit uses positive or negative feedback. (1)

5.4.4 Explain the operation of the circuit with reference to the input and trigger voltage levels. (4)

5.4.5 Predict how an increase in the value of $\mathbf{R_1}$ will affect the trigger voltage level. (1)

5.4.

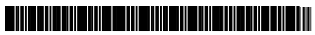

6 Draw the output signal on the ANSWER SHEET for QUESTION 5.4.6. (4)

5.

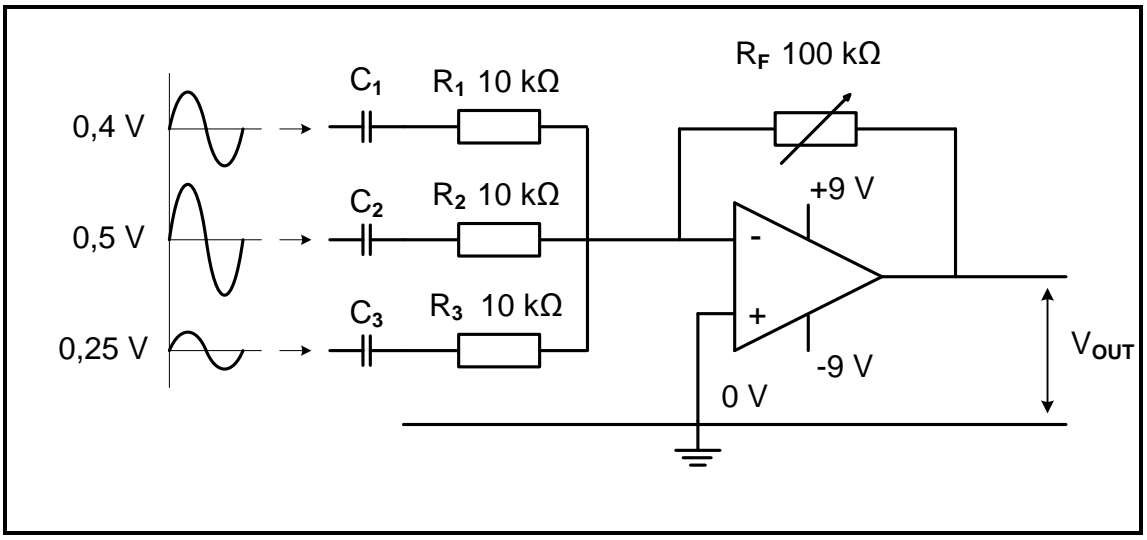

FIGURE 5.5: SUMMING AMPLIFIER

5 Refer to FIGURE 5.5 below and answer the questions that follow.

5.5.1 The variable resistor $\mathbf{R_F}$ serves a dual purpose. Name both purposes. (2)

5.5.2 Calculate the output voltage when the value of $\mathbf{R_F}$ is set to 78,26 kΩ. (3)

5.5.3 Explain how an increase in the value of $\mathbf{R_F}$ affects the gain of the amplifier. (1)

5.5.4 Describe why it is not recommended to increase the value of $\mathbf{R_F}$ beyond 78,26 kΩ. (4)

5.5.5 Explain how this limitation can be overcome without changing the value of any of the resistors. (2)

5.

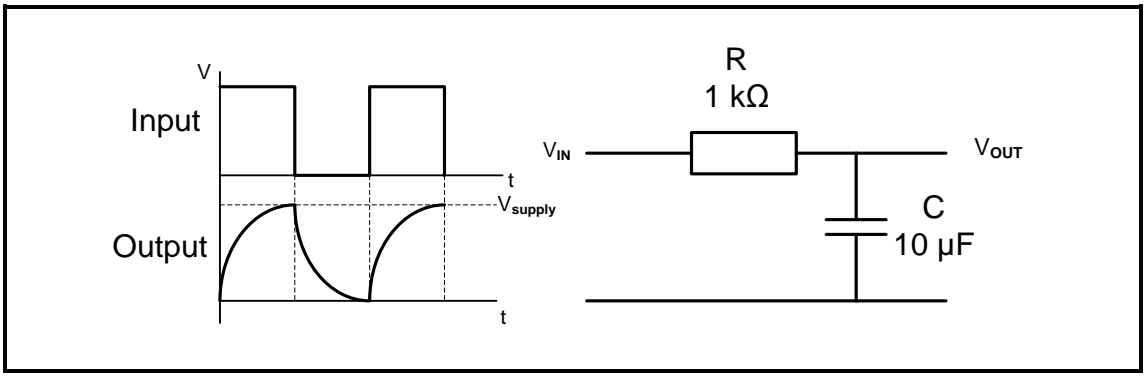

FIGURE 5.6: PASSIVE RC INTEGRATOR

6 Refer to FIGURE 5.6 below and answer the questions that follow.

5.6.1 Draw the output when the value of C is changed to 1 µF on the ANSWER SHEET for QUESTION 5.6.1. (3)

5.6.2 Draw the output when the value of C is changed to 100 µF on the ANSWER SHEET for QUESTION 5.6.2. (3)

[50]

QUESTION 6: AMPLIFIERS

6.1 Describe the term *linear amplifier* with reference to amplifiers. (2)

6.2 Name ONE consideration when determining the amplifier class. (1)

6.

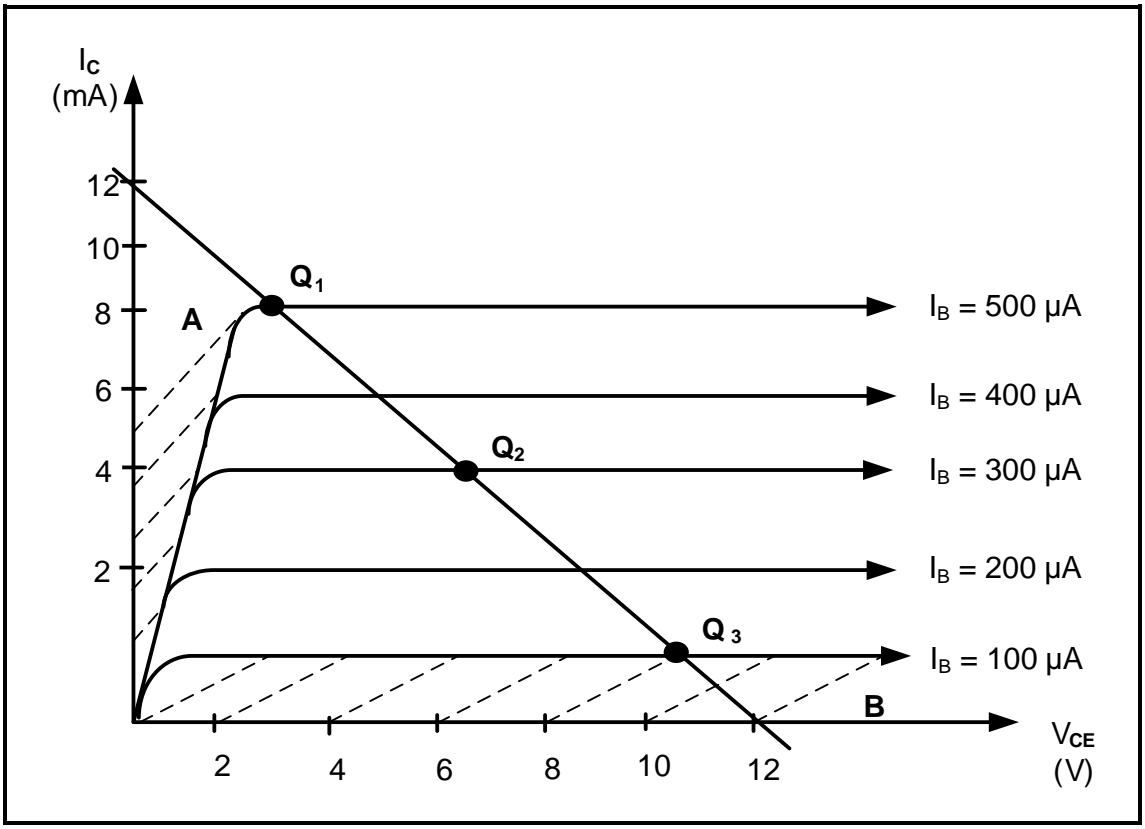

FIGURE 6.3: DC LOAD LINE

3 Refer to FIGURE 6.3 below and answer the questions that follow.

6.3.1 In which region (**A** or **B**) does the saturation point of the biased transistor occur? (1)

6.3.2 At which **Q**-point would class AB amplifiers be represented along the DC load line? (1)

6.3.3 Name ONE condition that affects the quiescent voltages and quiescent currents at Q_3. (1)

6.4 Briefly explain how class B amplifiers operate. (2)

6.

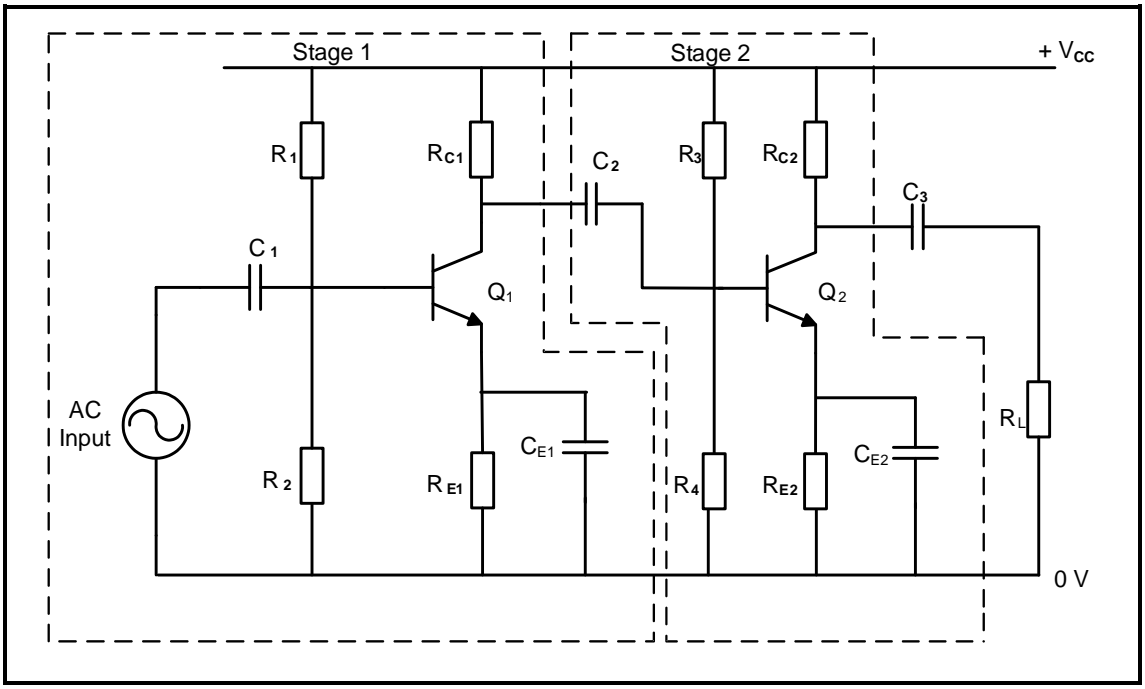

FIGURE 6.5: TWO-STAGE RC-COUPLED AMPLIFIER

5 Refer to FIGURE 6.5 below and answer the questions that follow.

6.5.1 State the purpose of using multi-stages in amplifiers. (1)

6.5.2 Calculate the total voltage gain in decibel of the circuit diagram if stage 1 has a voltage gain of 10 and stage 2 has a voltage gain of 15. (5)

6.5.3 Draw the output waveform across the load on the ANSWER SHEET for QUESTION 6.5.3. (3)

6.

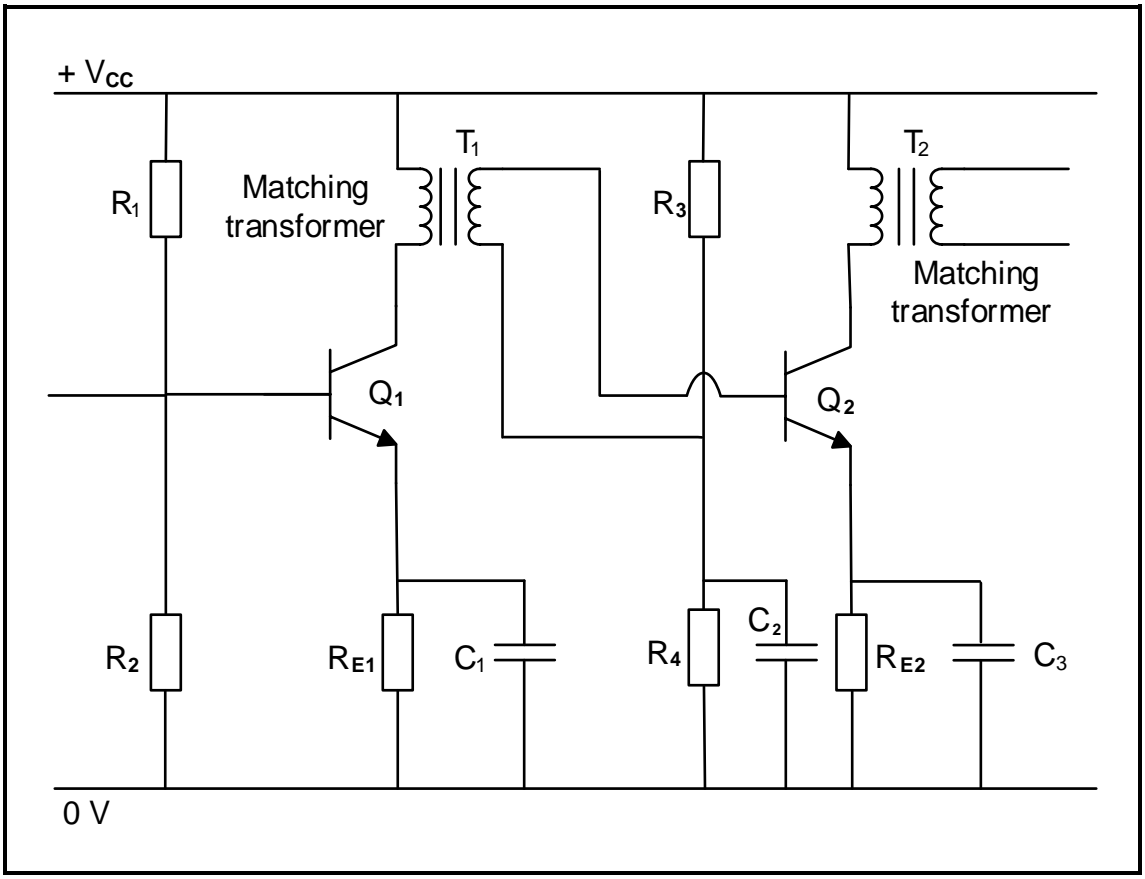

FIGURE 6.6: TRANSFORMER COUPLED AMPLIFIER

6 Refer to FIGURE 6.6 below and answer the questions that follow.

6.6.1 State the function of capacitor (C_2) connected across resistor R_4. (2)

6.6.2 Name ONE advantage of a transformer coupled amplifier. (1)

6.6.3 Explain why it is preferable to connect the load via an output transformer (T_2). (2)

6.

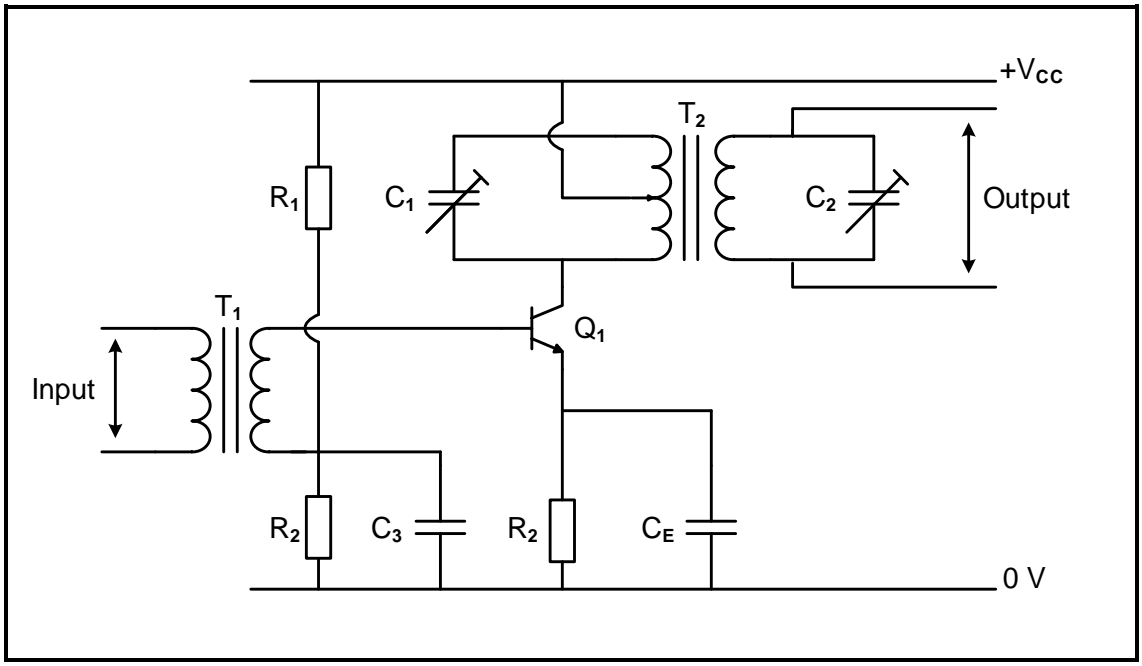

FIGURE 6.7: AMPLIFIER CIRCUIT DIAGRAM

7 Refer to FIGURE 6.7 below and answer the questions that follow.

6.7.1 Identify the amplifier in FIGURE 6.7. (1)

6.7.2 Describe the basic operation of the amplifier circuit. (2)

6.7.3 Give a reason why capacitor C_2 is connected across the secondary coil of transformer T_2. (2)

6.8 The power of an amplifier is 200 mW at a frequency of 20 kHz. When the frequency increases to 30 kHz, the power decreases to 100 mW. Calculate the power loss of the system in decibel. (3)

6.

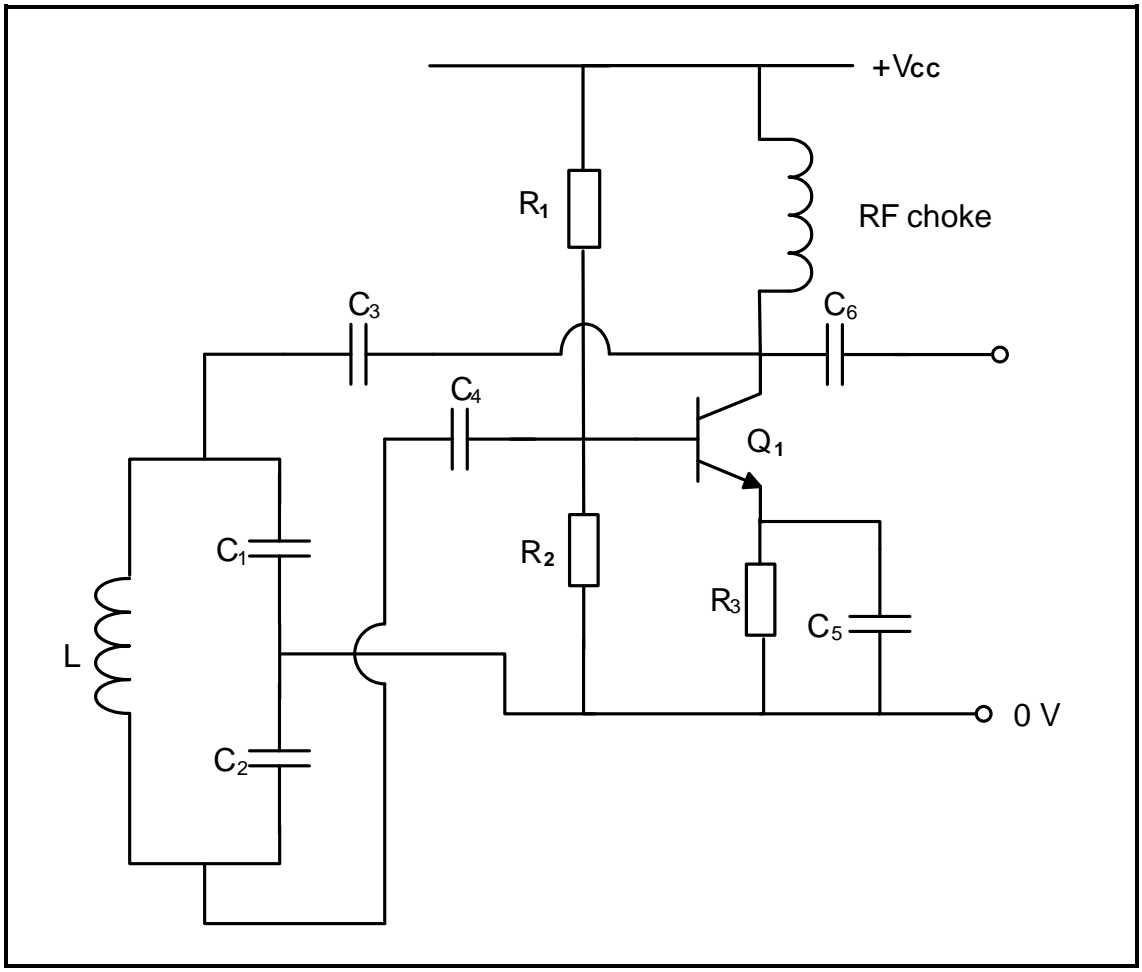

FIGURE 6.9: OSCILLATOR CIRCUIT DIAGRAM

9 Refer to FIGURE 6.9 below and answer the questions that follow.

6.9.1 Identify the oscillator circuit diagram in FIGURE 6.9. (1)

6.9.2 Briefly describe the function of the:

(a) Amplifier circuit (2)

(b) Tank circuit (2)

6.9.3 Explain why the feedback network (RF choke and **C_3**) is regarded as a filter. (2)

6.

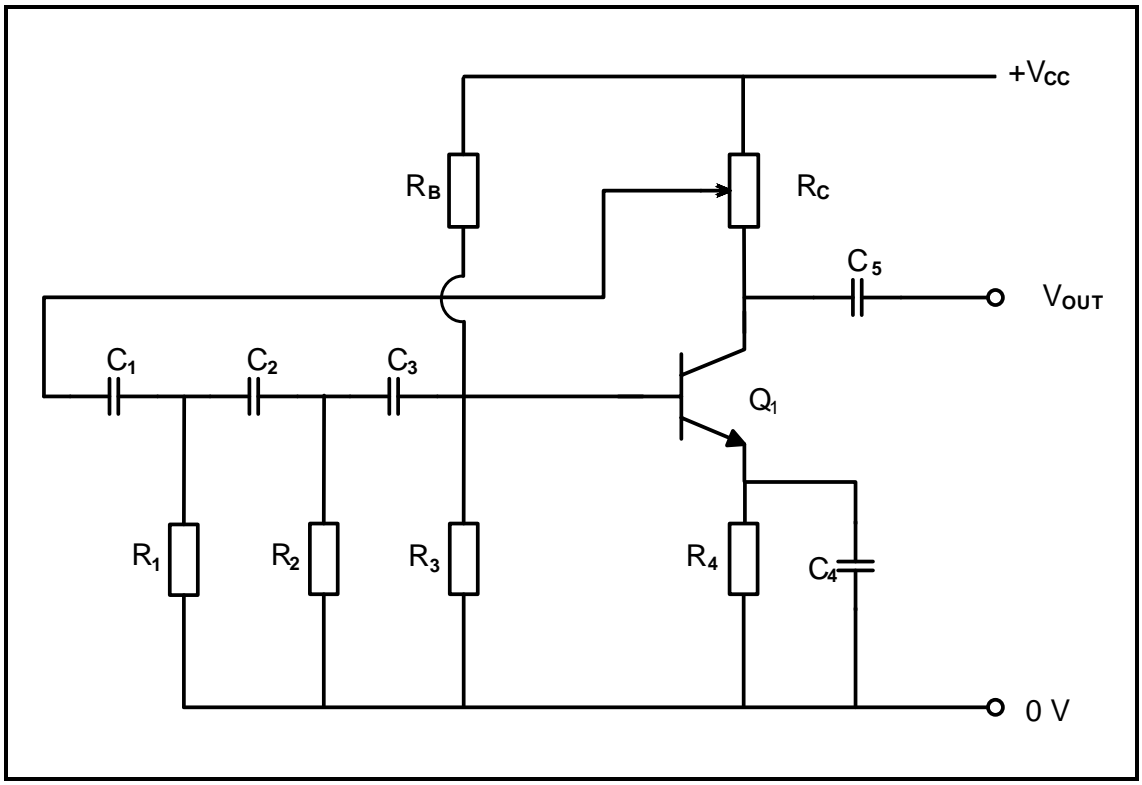

FIGURE 6.10: RC-PHASE SHIFT OSCILLATOR

10 Refer to FIGURE 6.10 of an RC-phase shift oscillator and answer the questions that follow.

6.10.1 State ONE function of R_3. (1)

6.10.2 Describe how the RC-phase shift oscillator achieves its phase shift of 360° during its operation. (4)

6.10.3 Calculate the oscillation frequency of the oscillator circuit if $R_1 = R_2 = R_3 = 10\ k\Omega$ and $C_1 = C_2 = C_3 = 0{,}001\ \mu F$. (3)

[45]

TOTAL: 200

FORMULA SHEET

RLC CIRCUITS

$P = V \times I \times \cos\theta$

$X_L = 2\pi fL$

$X_C = \frac{1}{2\pi fC}$

$f_r = \frac{1}{2\pi\sqrt{LC}}$ OR $f_r = \frac{f_2 + f_1}{2}$

$BW = \frac{f_r}{Q}$ OR $BW = f_2 - f_1$

SERIES

$V_R = IR$

$V_L = IX_L$

$V_C = IX_C$

$I_T = \frac{V_T}{Z}$ OR $I_T = I_R = I_C = I_L$

$Z = \sqrt{R^2 + (X_L - X_C)^2}$

$V_T = \sqrt{V_R^2 + (V_L - V_C)^2}$ OR $V_T = IZ$

$\cos\theta = \frac{R}{Z}$ OR $\cos\theta = \frac{V_R}{V_T}$

$Q = \frac{X_L}{R} = \frac{X_C}{R} = \frac{V_L}{V_T} = \frac{V_C}{V_T} = \frac{1}{R}\sqrt{\frac{L}{C}}$

PARALLEL

$V_T = V_R = V_L = V_C$

$I_R = \frac{V_T}{R}$

$I_C = \frac{V_T}{X_C}$

$I_L = \frac{V_T}{X_L}$

$I_T = \sqrt{I_R^2 + (I_L - I_C)^2}$

$Z = \frac{V_T}{I_T}$

$\cos\theta = \frac{I_R}{I_T}$

$Q = \frac{R}{X_L} = \frac{R}{X_C}$

SEMICONDUCTOR DEVICES

Gain $A_V = \frac{V_{OUT}}{V_{IN}} = -\frac{R_F}{R_{IN}}$ $A_V = 1 + \frac{R_F}{R_{IN}}$

$V_{OUT} = V_{IN} \times \left(-\frac{R_F}{R_{IN}}\right)$

$V_{OUT} = V_{IN} \times \left(1 + \frac{R_F}{R_{IN}}\right)$

SWITCHING CIRCUITS

$V_{OUT} = -\left(V_1\frac{R_F}{R_1} + V_2\frac{R_F}{R_2} + \ldots V_N\frac{R_F}{R_N}\right)$

Gain $A_V = \frac{V_{OUT}}{V_{IN}} = \frac{V_{OUT}}{(V_1 + V_2 + \ldots V_N)}$

$V_{OUT} = -(V_1 + V_2 + \ldots V_N)$

AMPLIFIERS

$I_C = \frac{V_C}{R_C}$ $V_{CC} = V_{CE} + I_C R_C$

$V_B = V_{BE} + V_{RE}$

$A_V = \frac{V_{OUT}}{V_{IN}}$

$A_I = \frac{I_{OUT}}{I_{IN}}$

$A_P = \frac{P_{OUT}}{P_{IN}}$ OR $A_P = A_V \times A_I$

$\beta_T = \beta_1 \times \beta_2$ OR $A_{VT} = A_{V1} \times A_{V2} \times A_{V3} \times \ldots A_{Vn}$

$P_{IN} = I^2 \times Z_{IN}$ AND $P_{OUT} = I^2 \times Z_{OUT}$

OSCILLATION FREQUENCY

$f_o = \frac{1}{2 \times \pi\sqrt{LC}}$ OR $f_o = \frac{1}{2 \times \pi\sqrt{6}RC}$

GAIN IN DECIBELS

$A_I = 20\log_{10}\frac{I_{OUT}}{I_{IN}}$

$A_V = 20\log_{10}\frac{V_{OUT}}{V_{IN}}$ OR $A_V = 20\log_{10}A_{VT}$

$A_P = 10\log_{10}\frac{P_{OUT}}{P_{IN}}$ OR $A_P = 10\log_{10}\frac{P_2}{P_1}$

Copyright reserved

CENTRE NUMBER:							

EXAMINATION NUMBER:													

ANSWER SHEET

QUESTION 4: SEMICONDUCTORS

4.2.

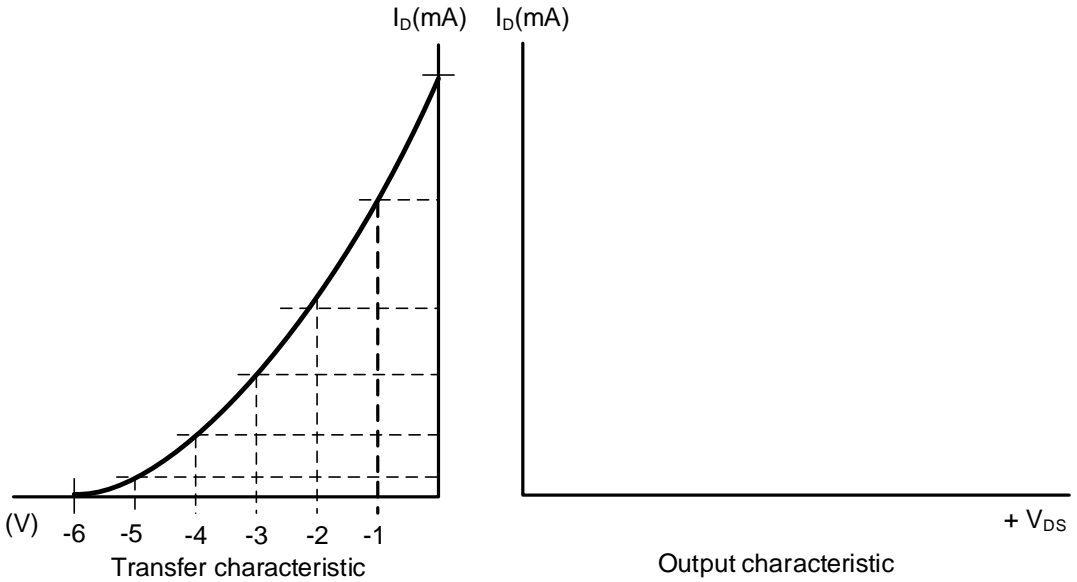

1 and 4.2.2

Transfer mark to answer book

MOD

(4.2.1)

Transfer mark to answer book

MOD

(4.2.2)

FIGURE 4.2 (4)

4.3.3

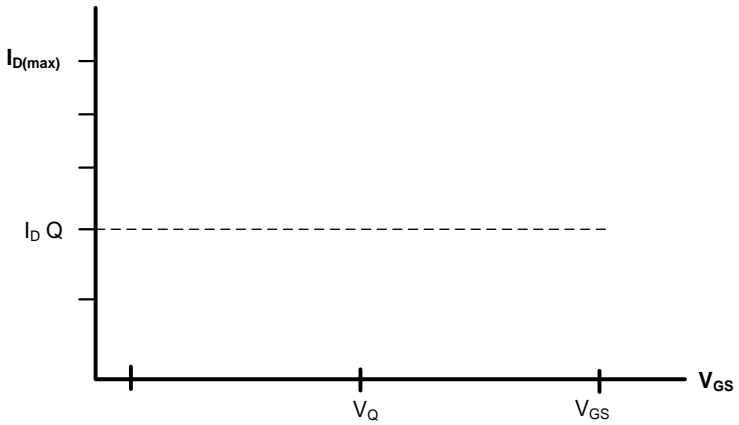

Transfer mark to answer book

MOD

FIGURE 4.3.3 (3)

CENTRE NUMBER:							

EXAMINATION NUMBER:													

ANSWER SHEET

4.7.3

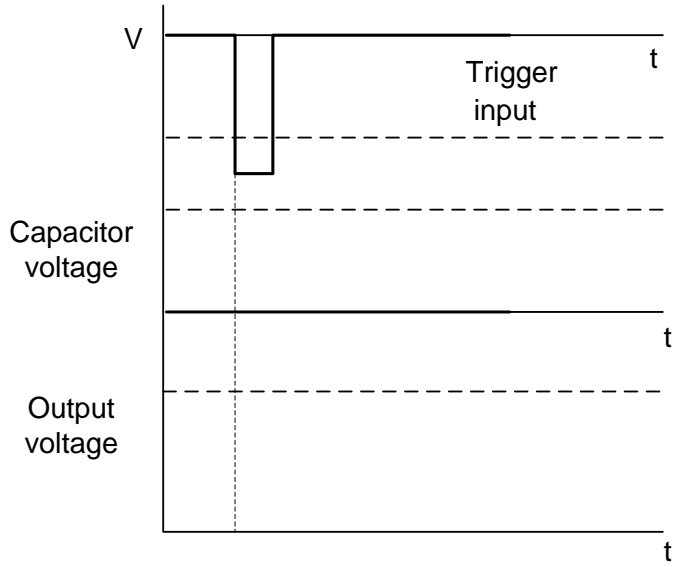

Transfer mark to answer book

MOD

FIGURE 4.7.3 (4)

QUESTION 5: SWITCHING CIRCUITS

5.3.5

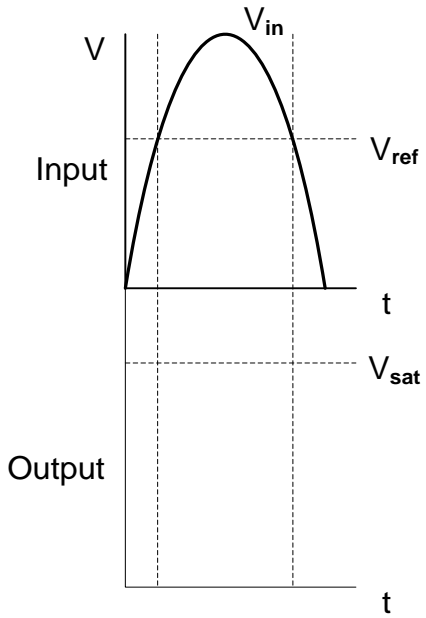

Transfer mark to answer book

MOD

FIGURE 5.3.5 (3)

Copyright reserved

CENTRE NUMBER:							

EXAMINATION NUMBER:													

ANSWER SHEET

5.4.6

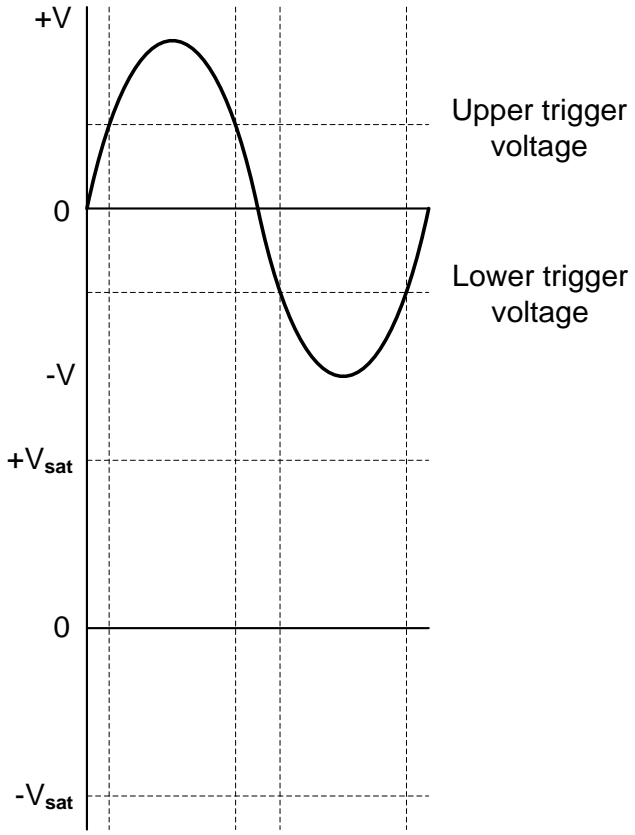

Transfer mark to answer book

MOD

FIGURE 5.4.6 (4)

5.6.1

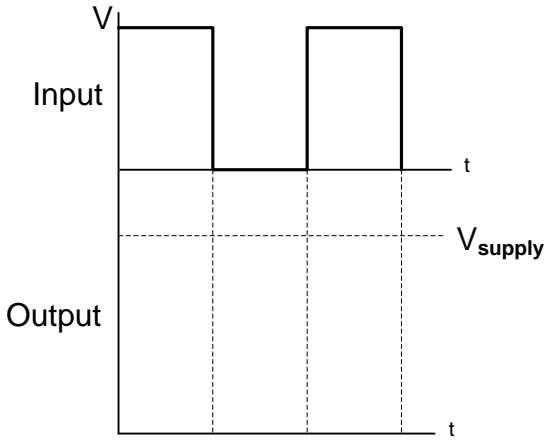

Transfer mark to answer book

MOD

FIGURE 5.6.1 (3)

Copyright reserved

CENTRE NUMBER:							

EXAMINATION NUMBER:													

ANSWER SHEET

5.6.2

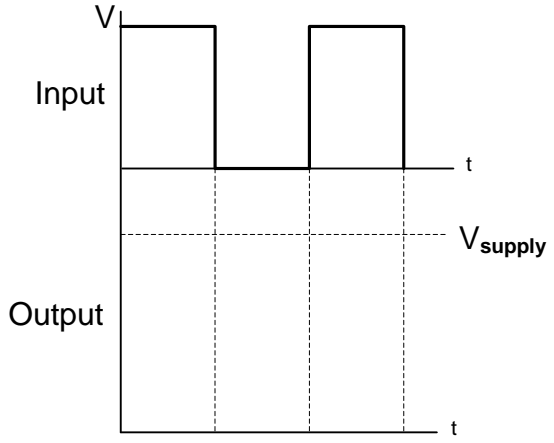

Transfer mark to answer book

MOD

FIGURE 5.6.2 (3)

QUESTION 6: AMPLIFIERS

6.5.3

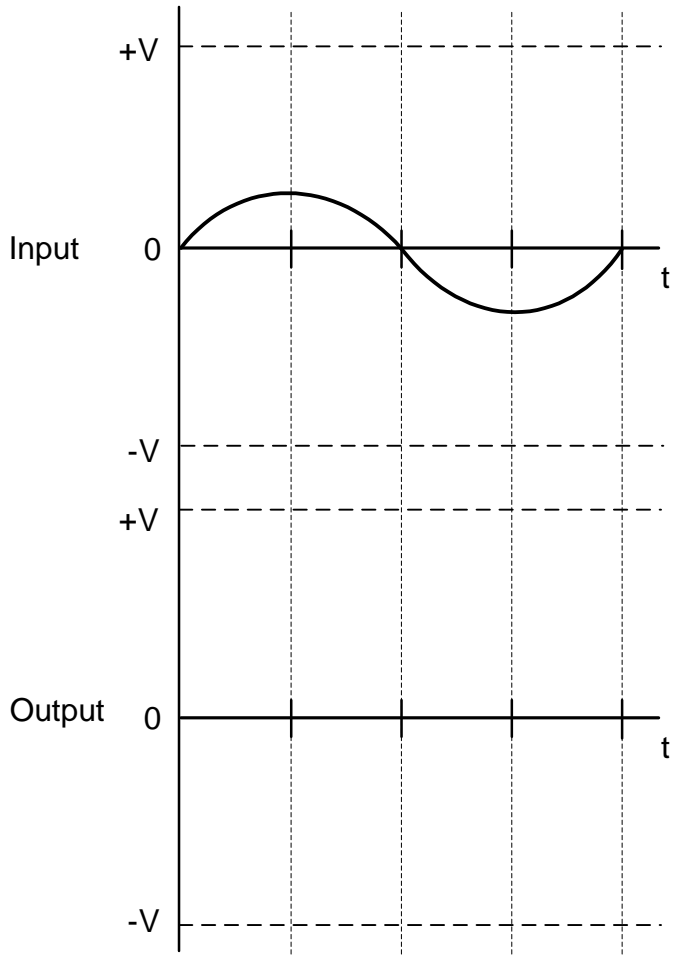

Transfer mark to answer book

MOD

FIGURE 6.5.3 (3)

Copyright reserved